Biology 11 Name: _____ Date: _____ Block: _____

Label (there are 10) and Colour the following Diagrams:
You may use your notes

Mitosis

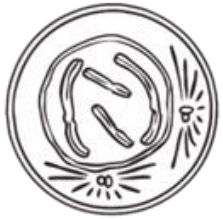

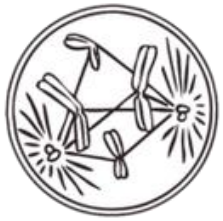

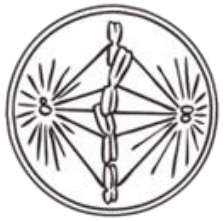

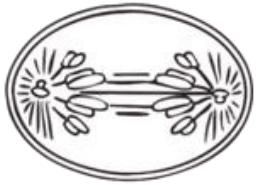

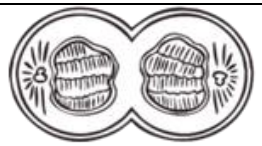

Meiosis

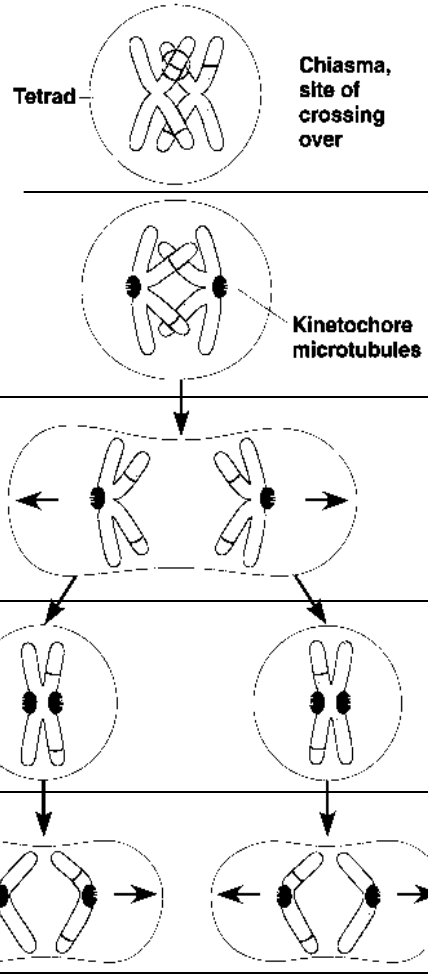

©1999 Addison Wesley Longman, Inc.

Biology 11 Name: _____ Date: _____ Block: _____

Answer the following Questions:

1. Identify 2 similarities between Mitosis and Meiosis.

2. Identify 2 differences between Mitosis and Meiosis.

3. Why are these differences important? Explain.